Collins

Collins School Atlas

Atlas publishers since 1826

Grade 6 Worksheets

Worksheet 1: World Physical

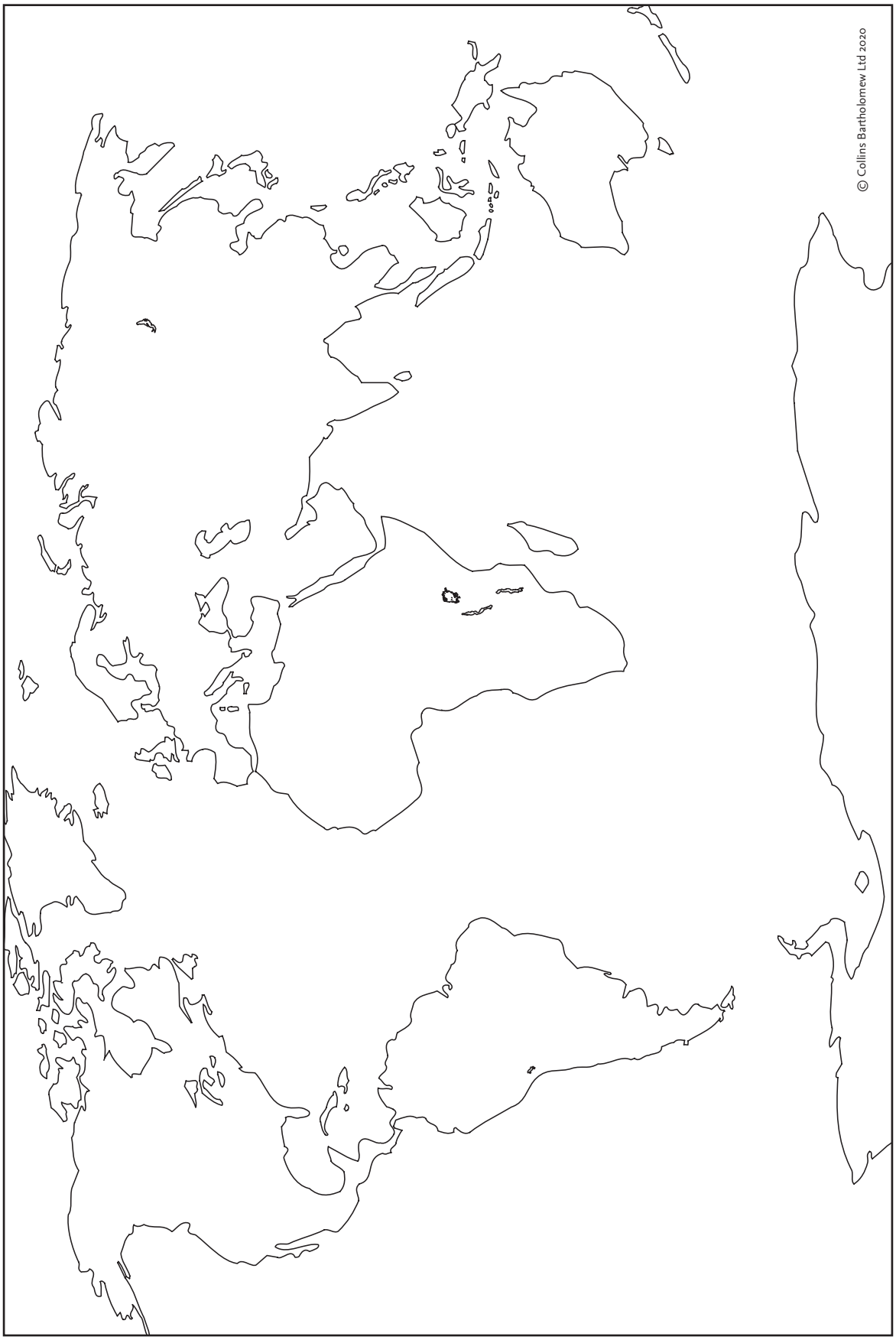

Locate and name these mountain ranges on the World map.

Alps; Rocky Mountains; Andes; Ural Mountains; Himalayas

Worksheet 2: World Physical

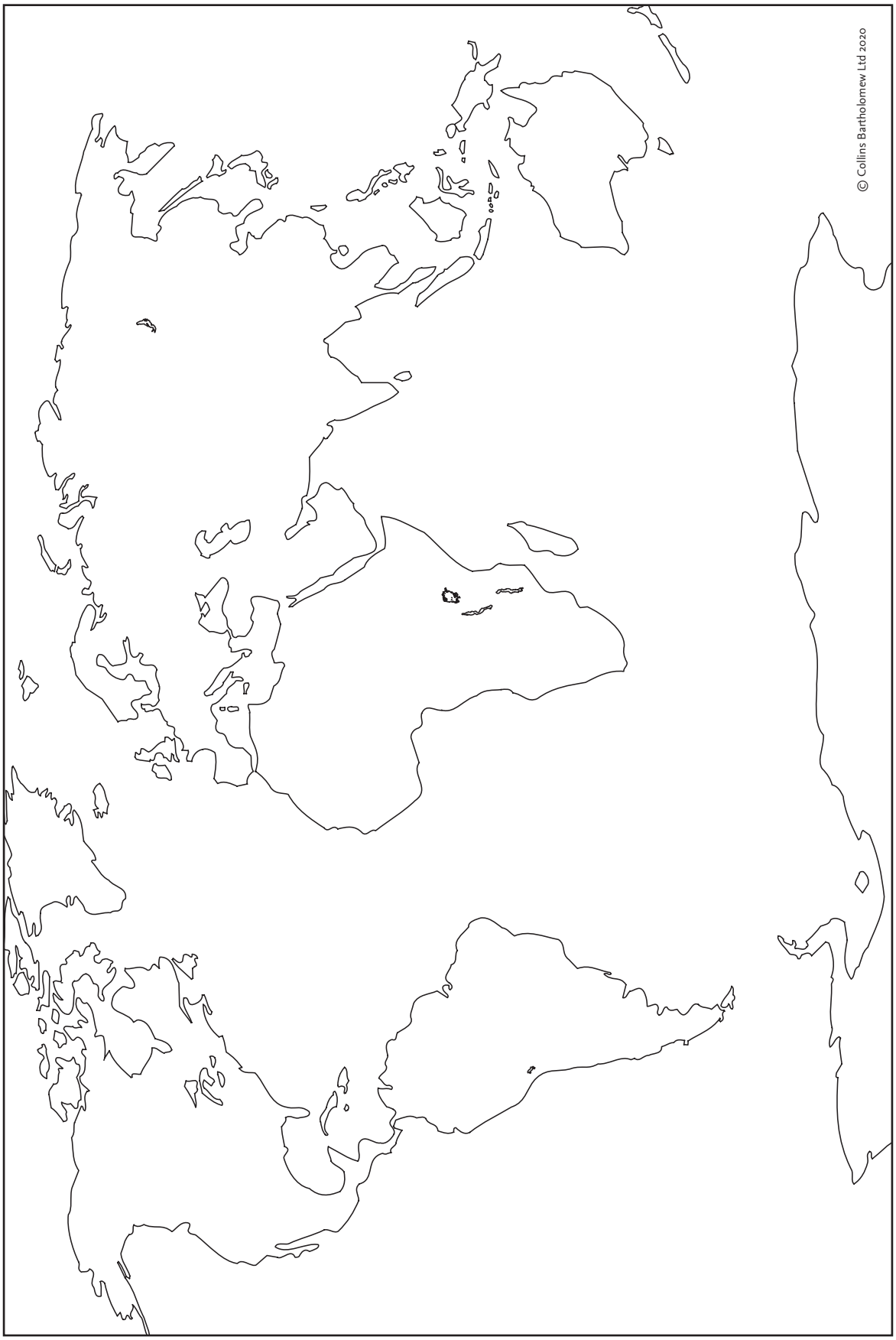

Locate and name these plateaus and plains on the World map.

Great Plains; Nullarbor Plain; Colorado Plateau; Deccan Plateau; North China Plain

Worksheet 3: World Physical

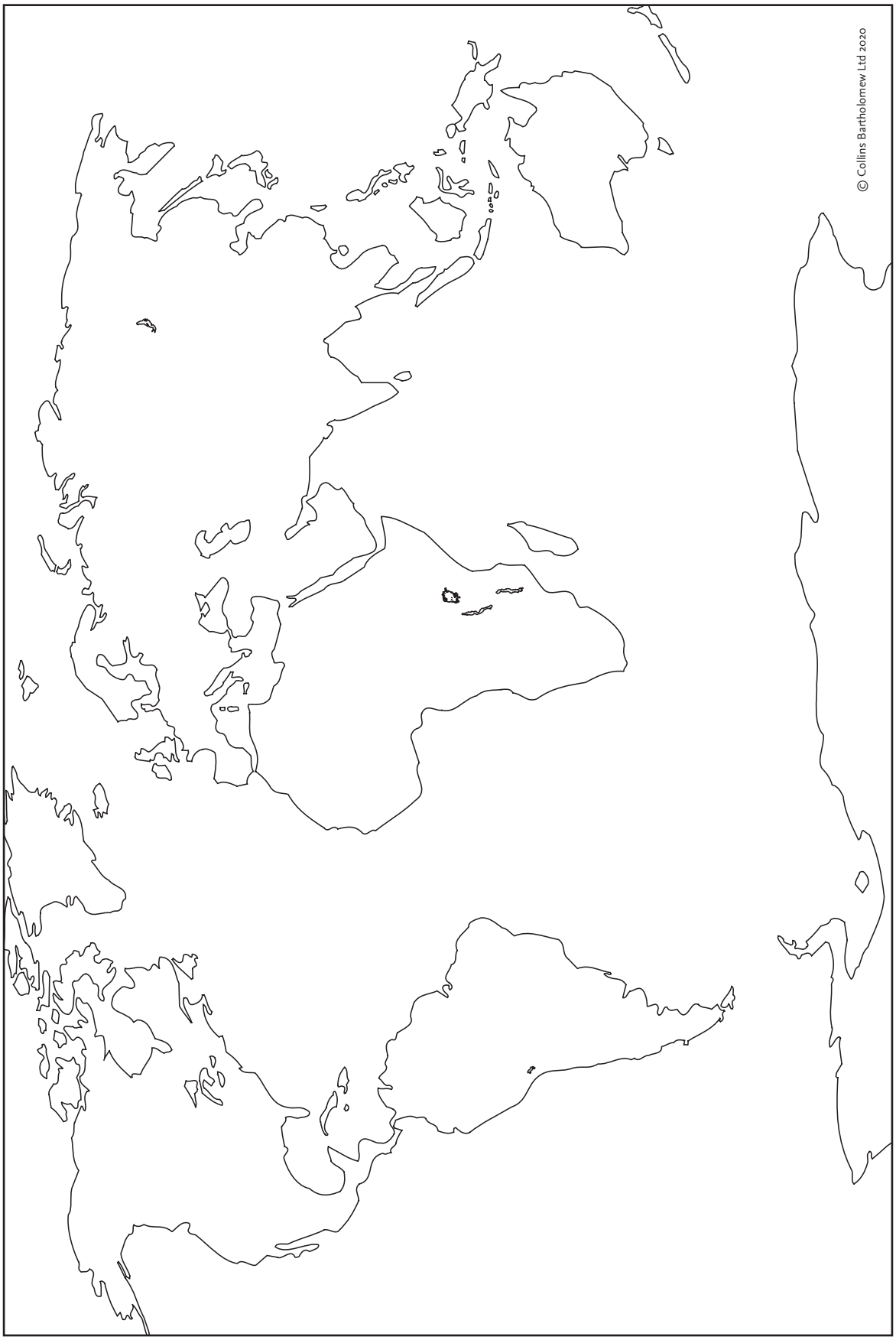

Locate and name these seas and lakes on the World map.

Arabian Sea; Black Sea; Caspian Sea; Caribbean Sea; Lake Huron; Lake Baikal; Lake Titicaca; Lake Victoria

Worksheet 4: World Physical

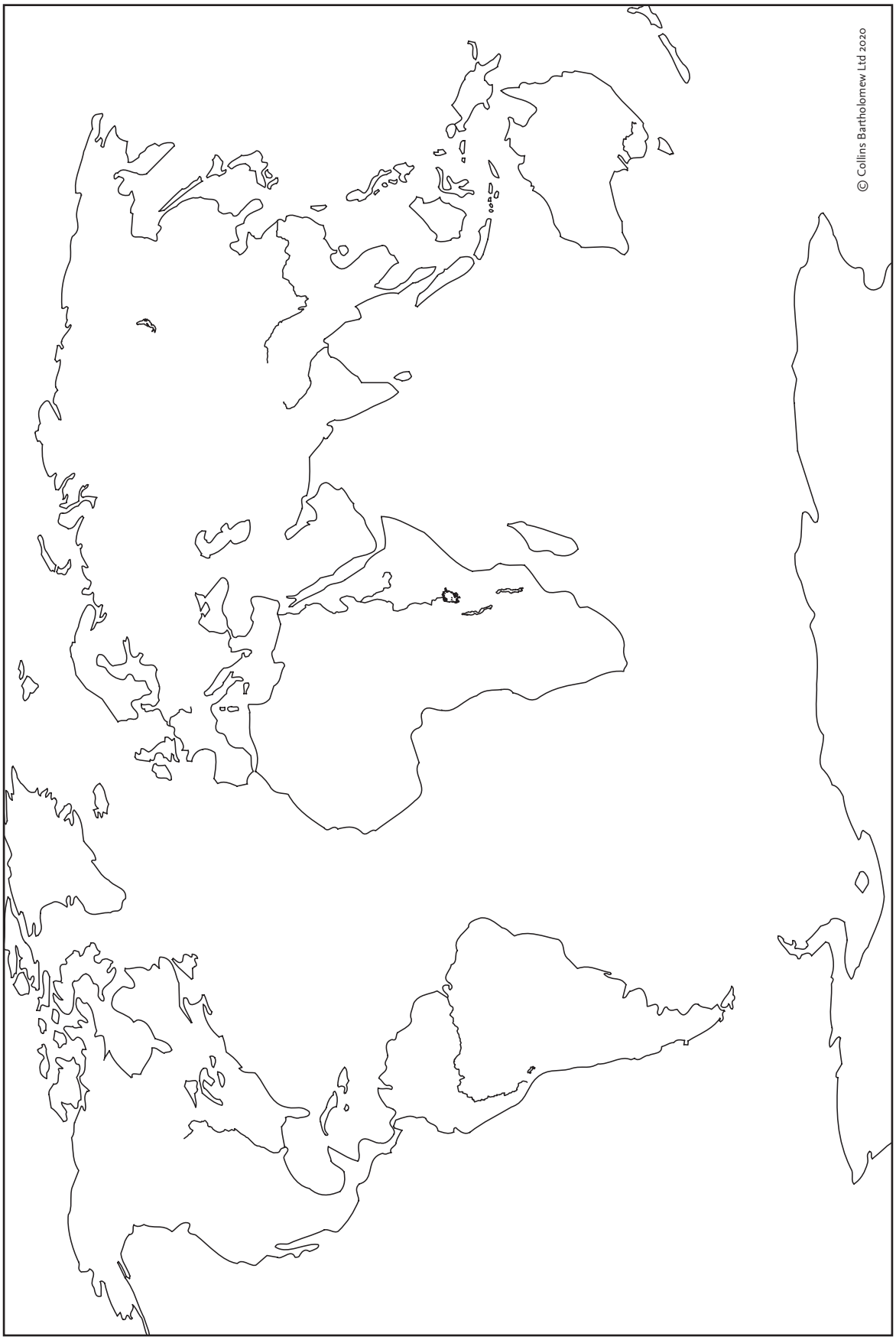

Locate and name these rivers on the World map.

Mississippi; Amazon; Rhine; Ganga; Chang Jiang; Murray; Nile

Worksheet 5: World Minerals and Fuels

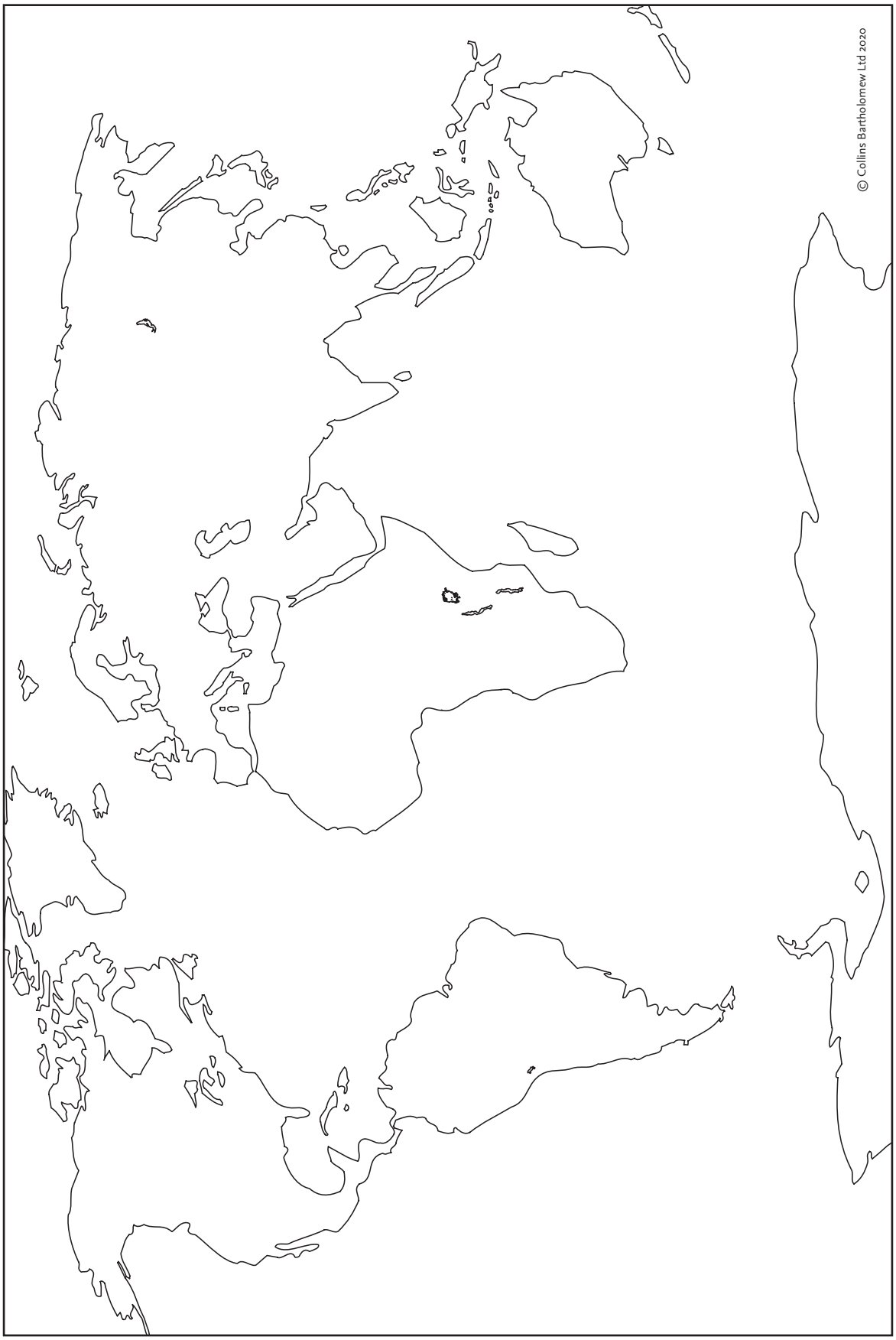

Mark one region producing each of these minerals and fuels on the World map. Use page 111 of your atlas. Iron ore; Coal; Bauxite; Copper; Oil

Worksheet 6: North America Political

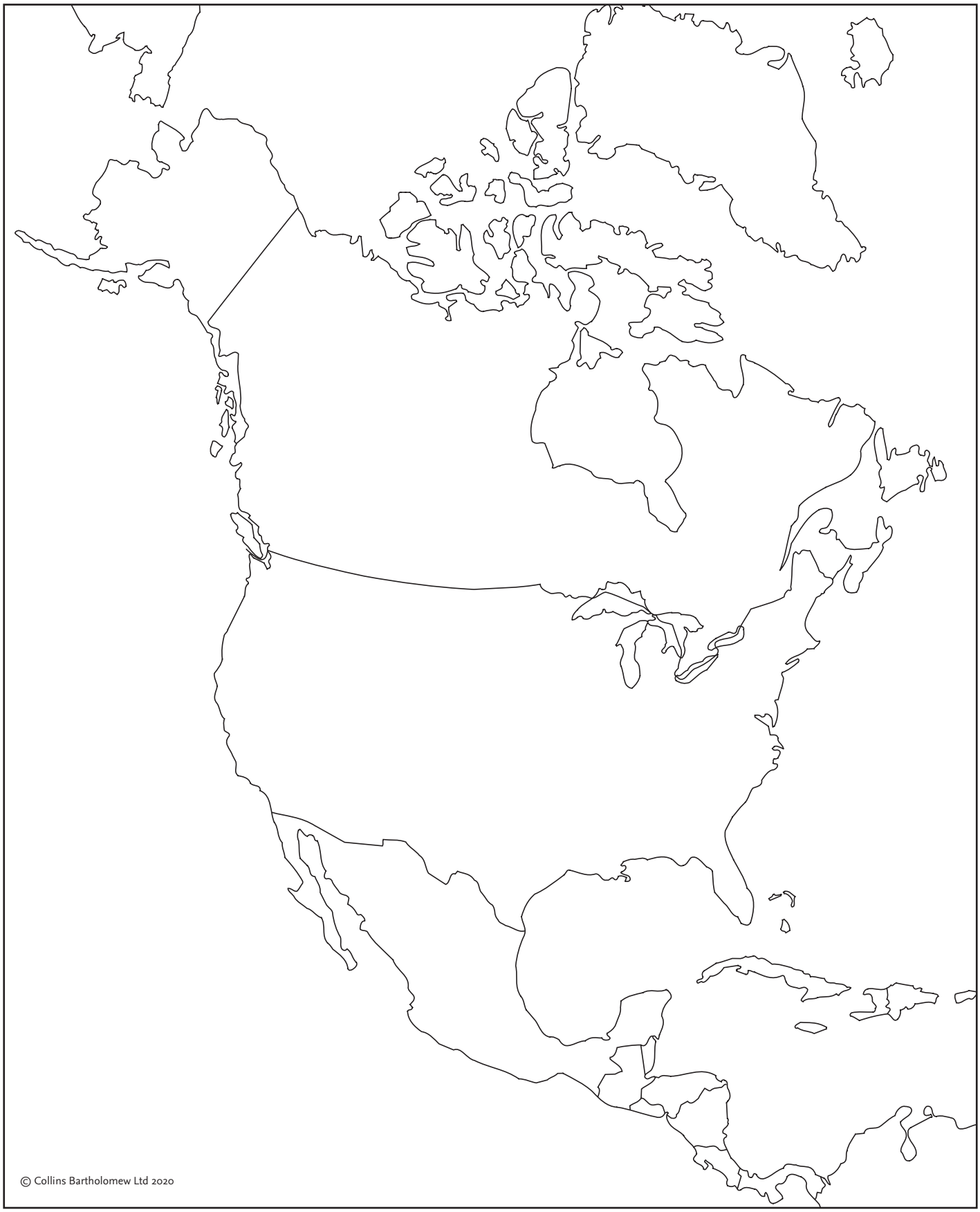

Locate and name these the countries and their capital cities on the map of North America.

Canada; United States of America; Mexico; Cuba; Nicaragua; Jamaica

Worksheet 7: North America Physical

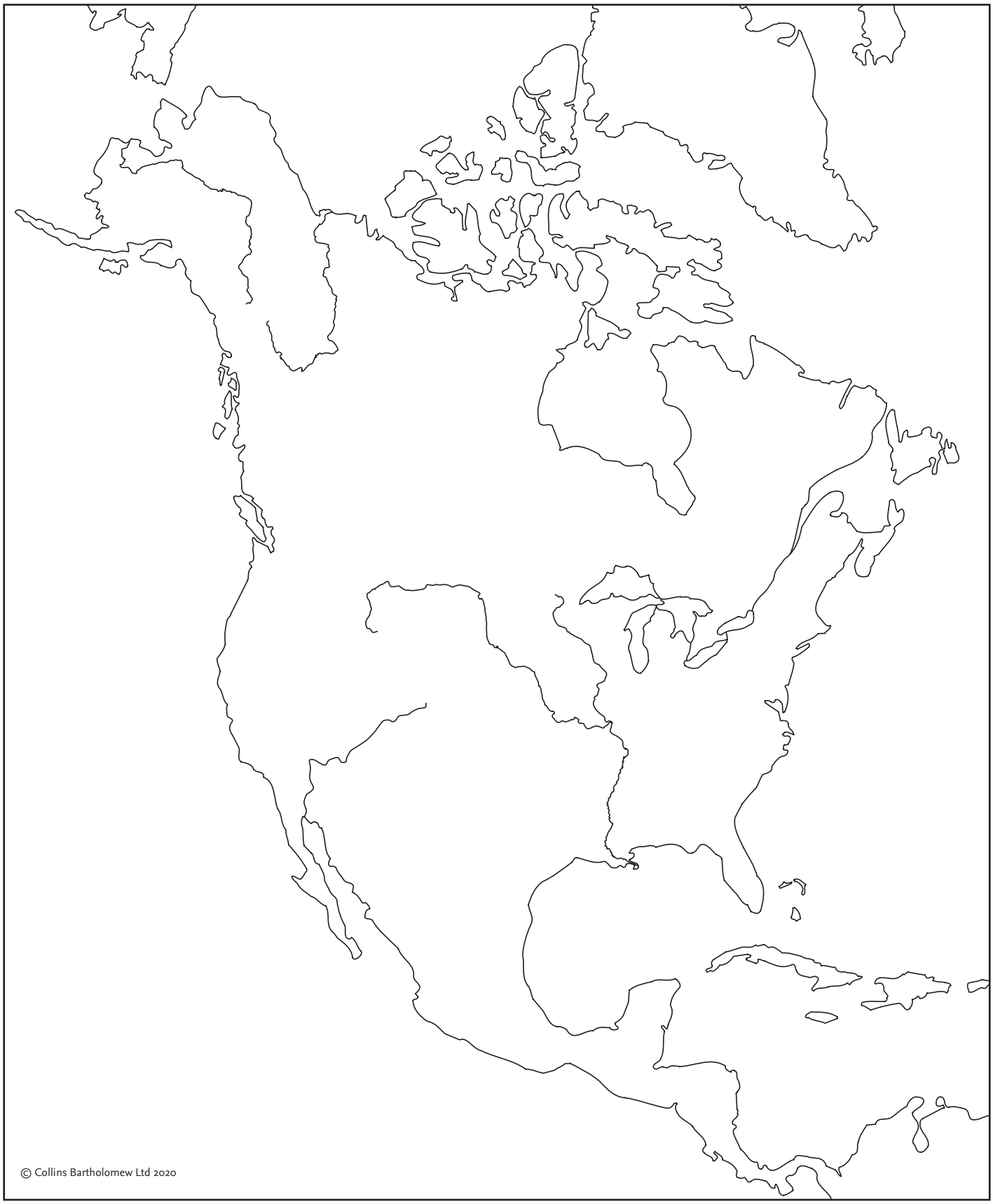

Locate and name these places on the map of North America.

Sierra Nevada; Canadian Shield; Great Plains; Appalachian Mountains; Yucatan; St Lawrence (river); Lake Superior; Lake Ontario

Worksheet 8: South America Political

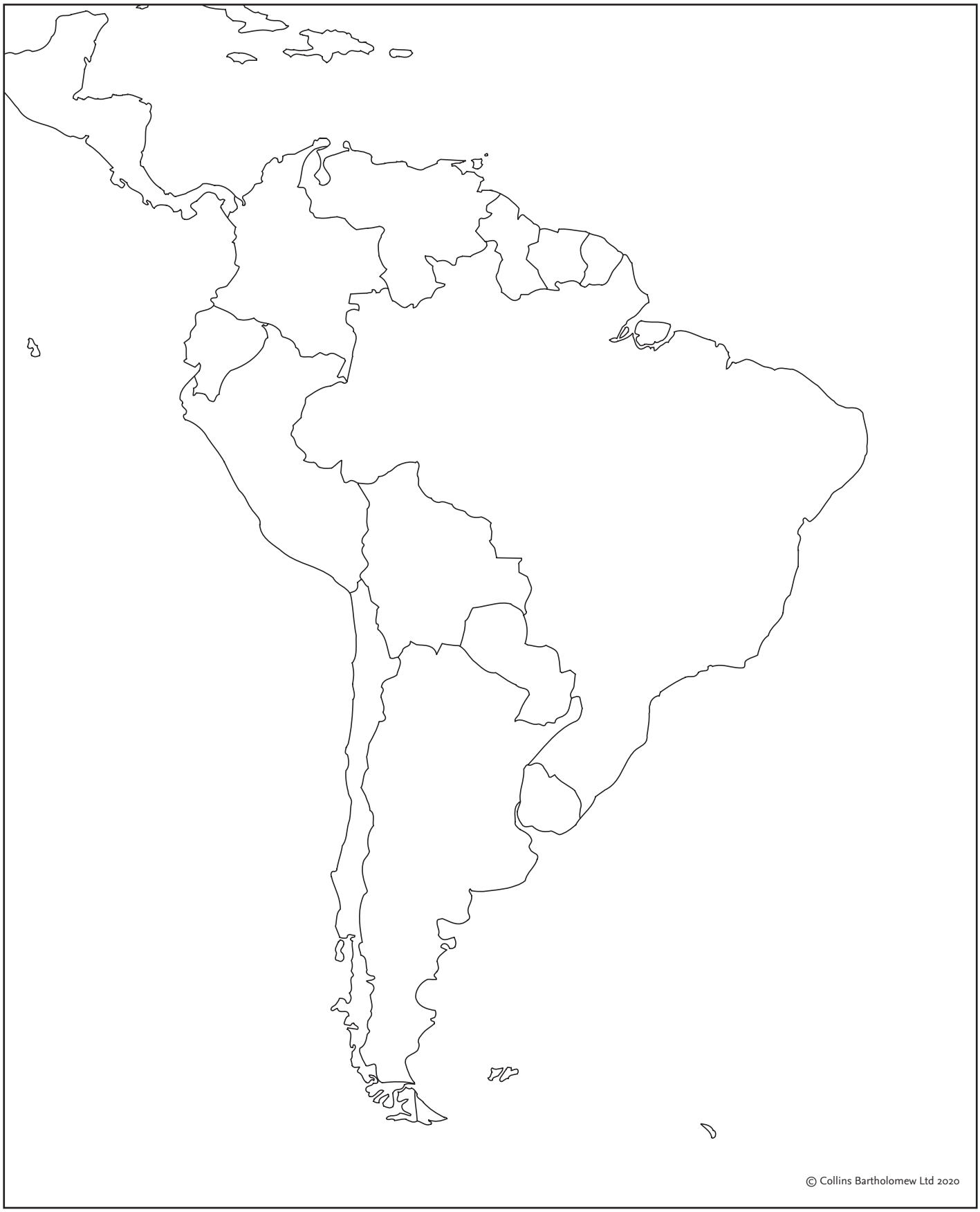

Name the countries and their capital cities on the map of South America.

Argentina; Chile; Uruguay; Peru; Brazil; Venezuela

Worksheet 9: South America Physical

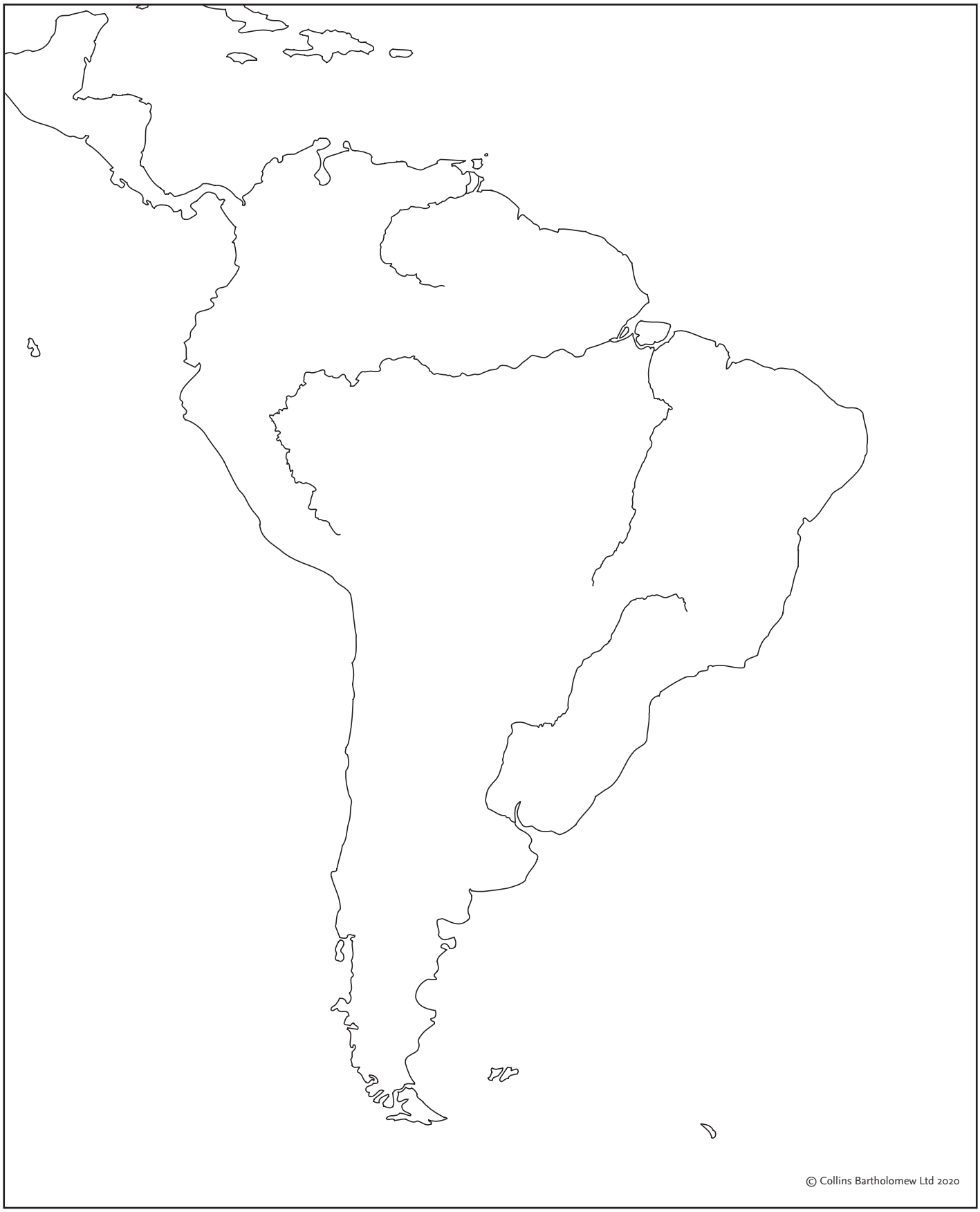

Locate and name these places on the map of South America.

Andes; Brazilian Highlands; Amazon (river); Lake Titicaca; Falkland Islands

Worksheet 10: India History

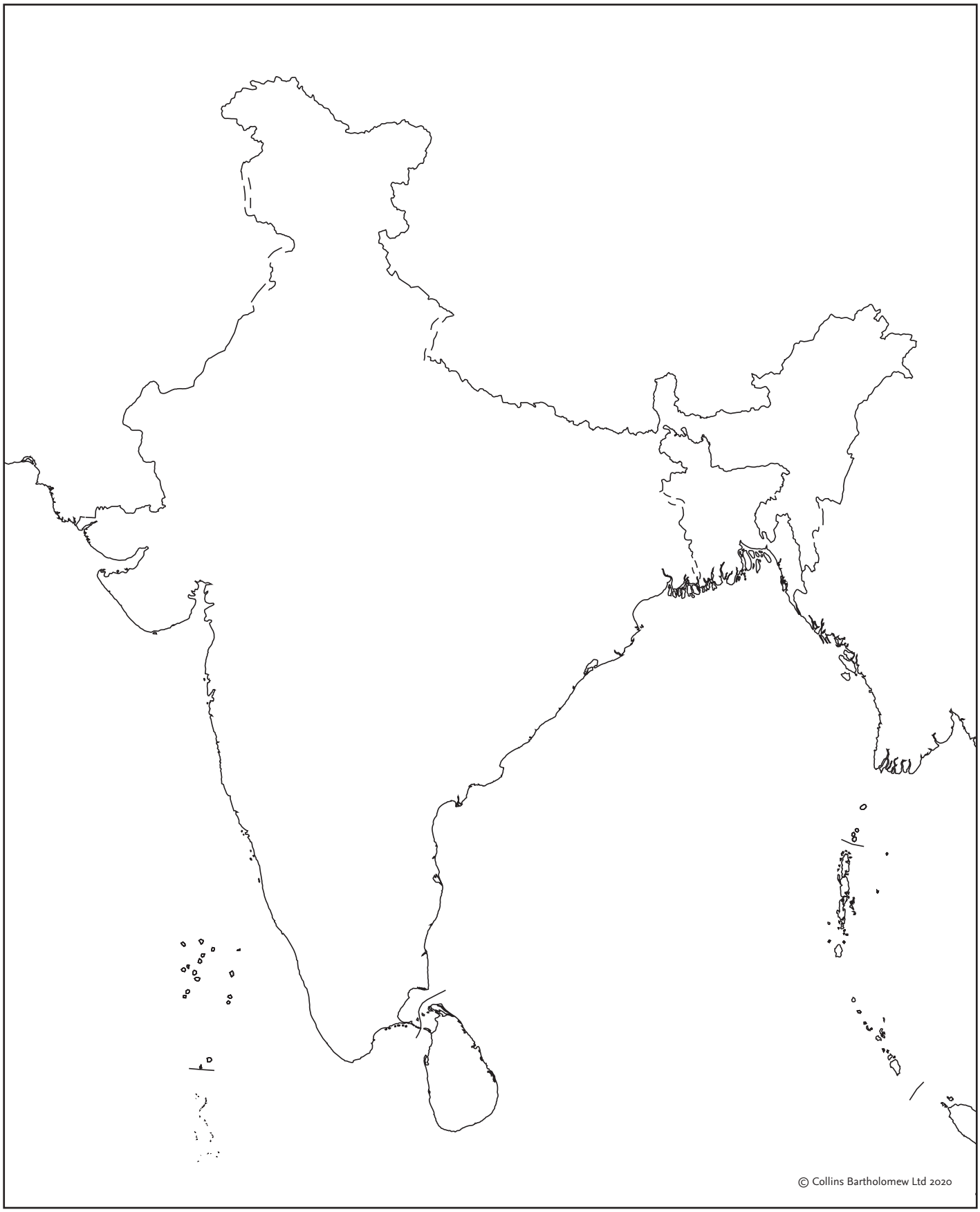

Locate and name sites of Indus Valley Civilization on the map.

Ropar; Kalibangan; Dholavira; Surkotada; Chanhu-Daro

Worksheet 11: India History

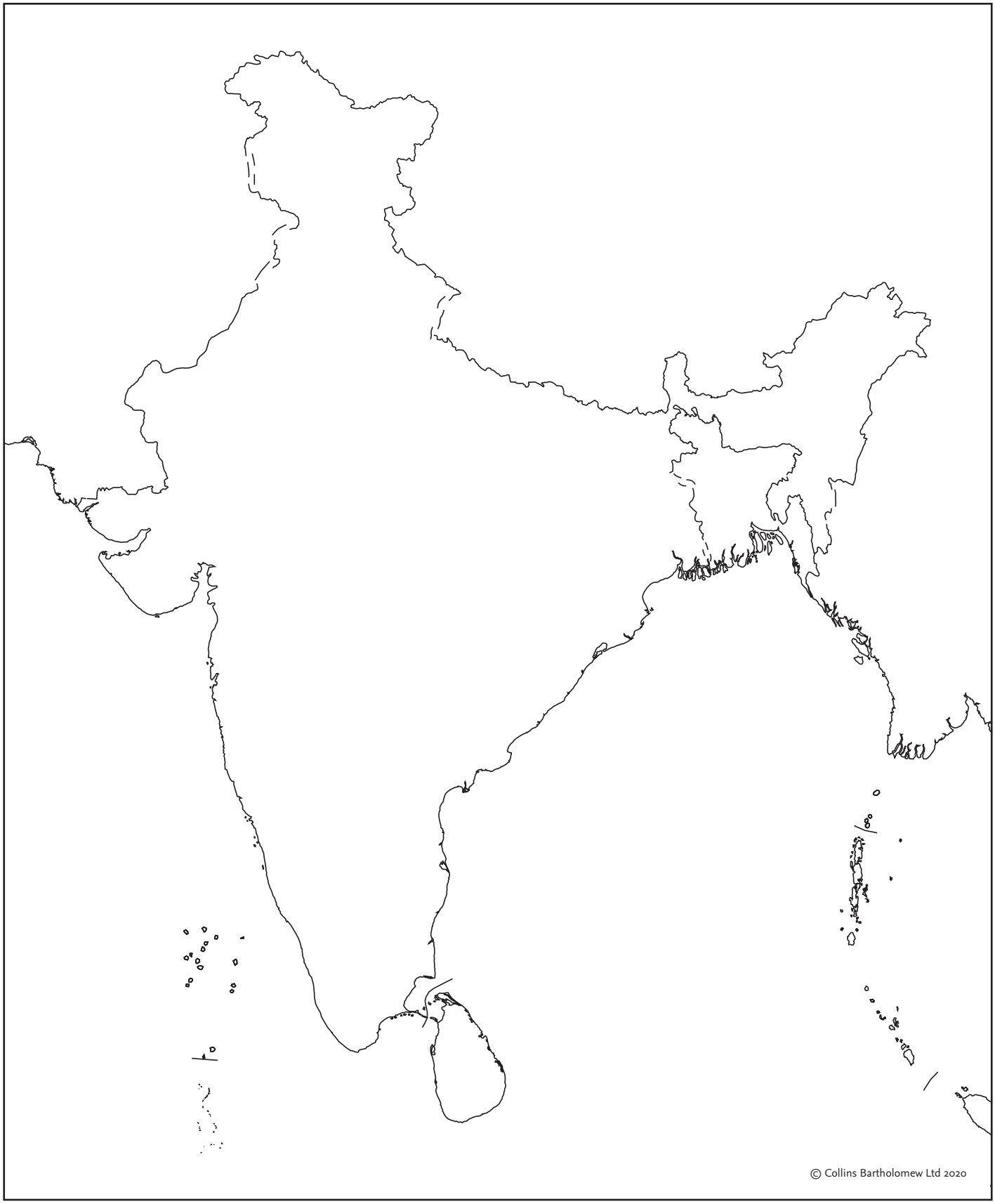

Mark the extent of the Mauryan Empire 322-185 BCE. Locate and name two modern towns and two pillar edicts on the map.

Worksheet 12: India History

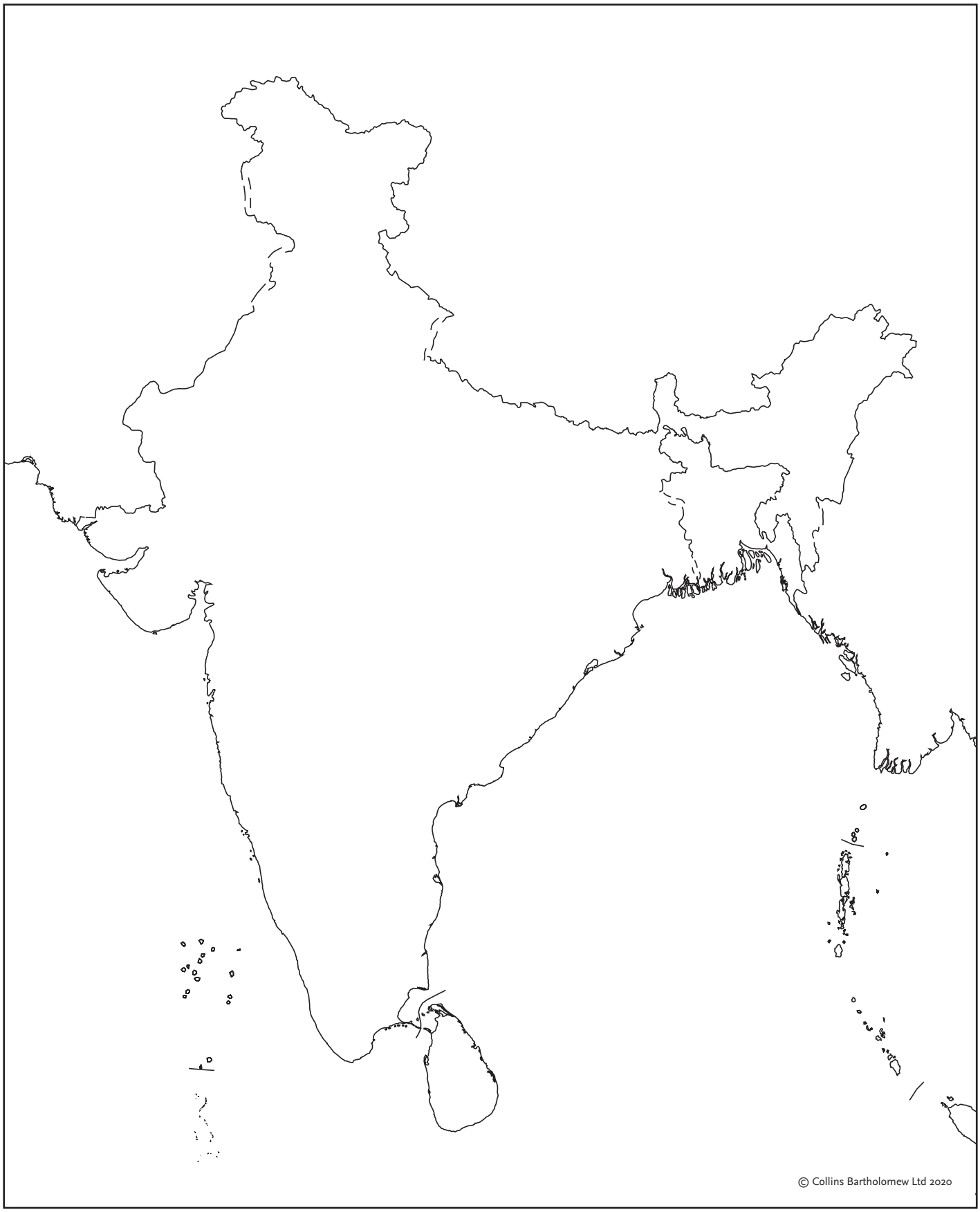

Locate and name major sites of Gupta Empire on the map.

Ayodhya; Malwa; Kausambi; Kanauj; Nagas